Cambridge International AS & A Level

Cambridge International Examinations
Cambridge International Advanced Subsidiary and Advanced Level

GEOGRAPHY **9696/23**

Paper 2 Advanced Physical Options **October/November 2014**

INSERT

1 hour 30 minutes

6197731846-I

READ THESE INSTRUCTIONS FIRST

This Insert contains all the Figures and the Photograph referred to in the questions.

This document consists of **5** printed pages and **3** blank pages.

DC (NH/SW) 81630/4
© UCLES 2014

CAMBRIDGE International Examinations

https://xtremepape.rs/

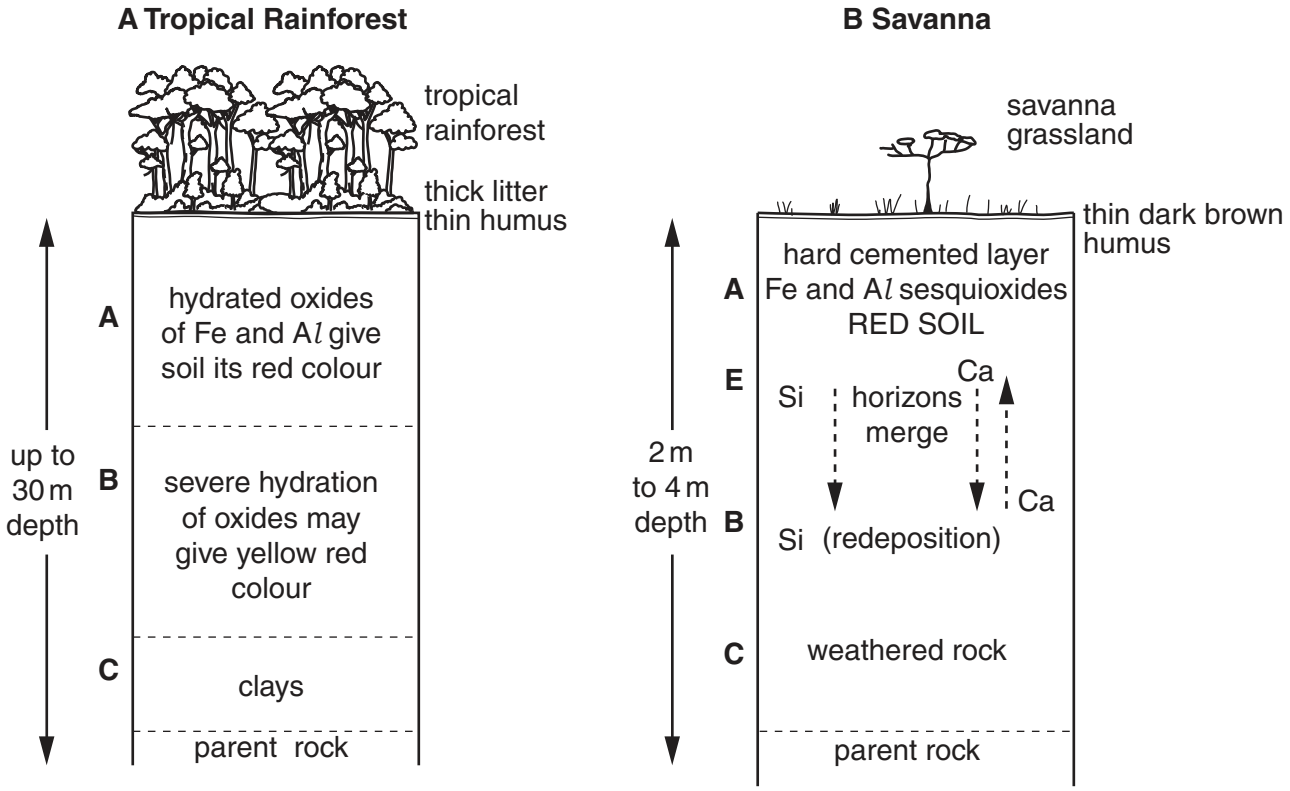

Fig. 1 for Question 1

Outline soil profiles

Key

Al – Aluminium
Ca – Calcium
Fe – Iron
Si – Silica

https://xtremepape.rs/

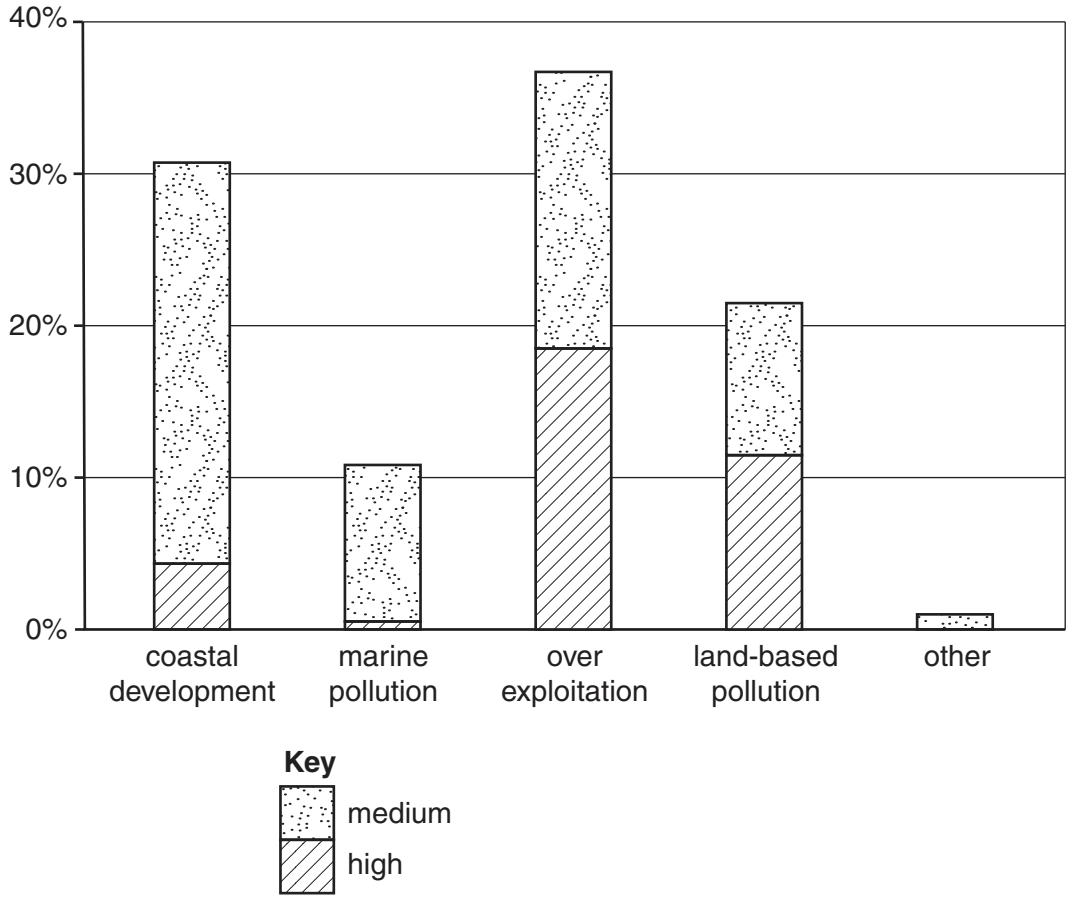

Fig. 2 for Question 4

Percentage of coral reefs threatened by changes to the conditions necessary for coral growth

https://xtremepape.rs/

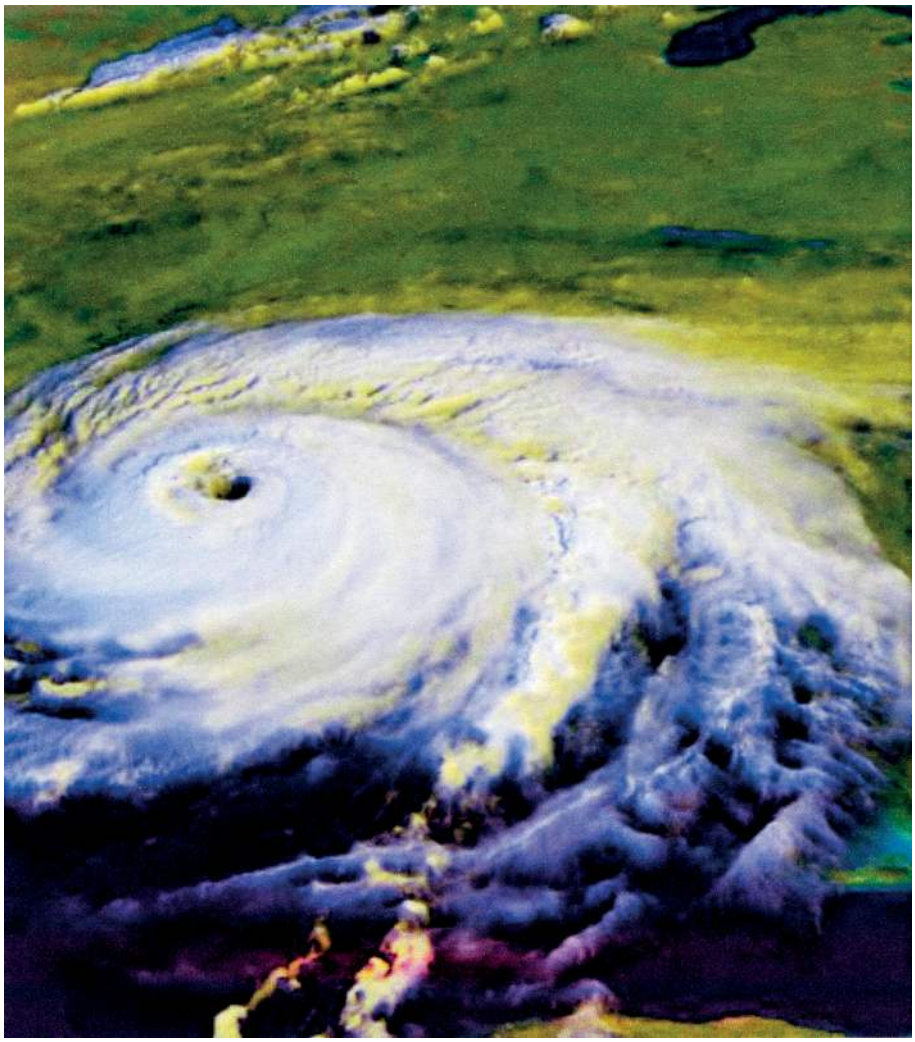

Photograph A for Question 6

Satellite image of a tropical storm, 'hurricane Ivan'

© UCLES 2014

https://xtremepape.rs/

Fig. 3 for Question 7

Main hot semi-arid environments of the world

https://xtremepape.rs/

BLANK PAGE

https://xtremepape.rs/

BLANK PAGE

© UCLES 2014

https://xtremepape.rs/

BLANK PAGE

Copyright Acknowledgements:

Question 6 Photograph A © http://environment.nationalgeographic.com/environment/natural-disasters/hurricane-profile/
Question 7 Fig. 3 © M.C. Peel, B.L. Finlayson & T. A. McMahon; Koppen_World_Map_Hi-Res.png.

Permission to reproduce items where third-party owned material protected by copyright is included has been sought and cleared where possible. Every reasonable effort has been made by the publisher (UCLES) to trace copyright holders, but if any items requiring clearance have unwittingly been included, the publisher will be pleased to make amends at the earliest possible opportunity.

Cambridge International Examinations is part of the Cambridge Assessment Group. Cambridge Assessment is the brand name of University of Cambridge Local Examinations Syndicate (UCLES), which is itself a department of the University of Cambridge.

© UCLES 2014

https://xtremepape.rs/